

# I myrens fodspor

## Opgaver

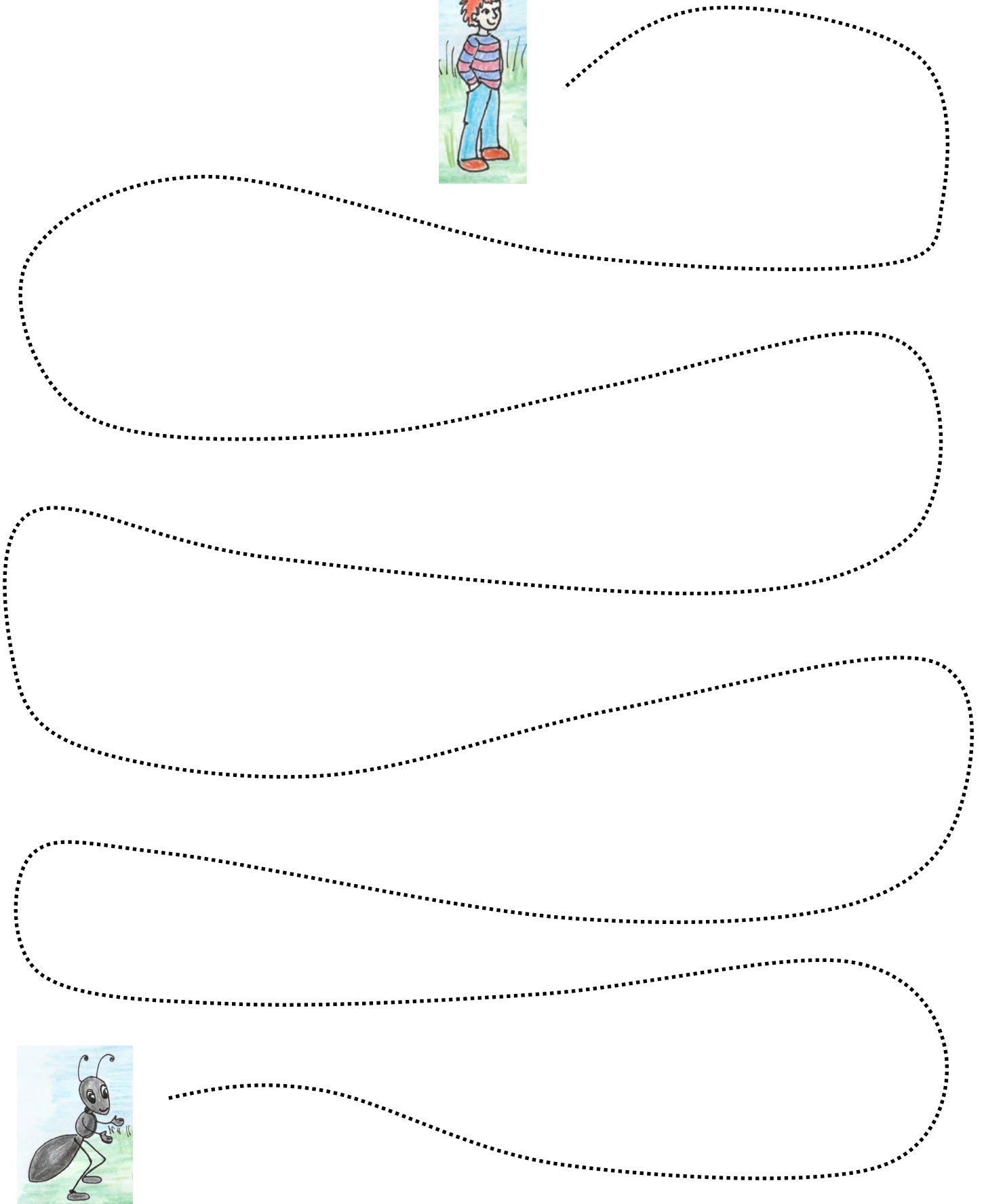


Tegn en ring om den største myre.


Tegn en firkant om den mindste myre.




Tegn efter prik vejen som myren går.



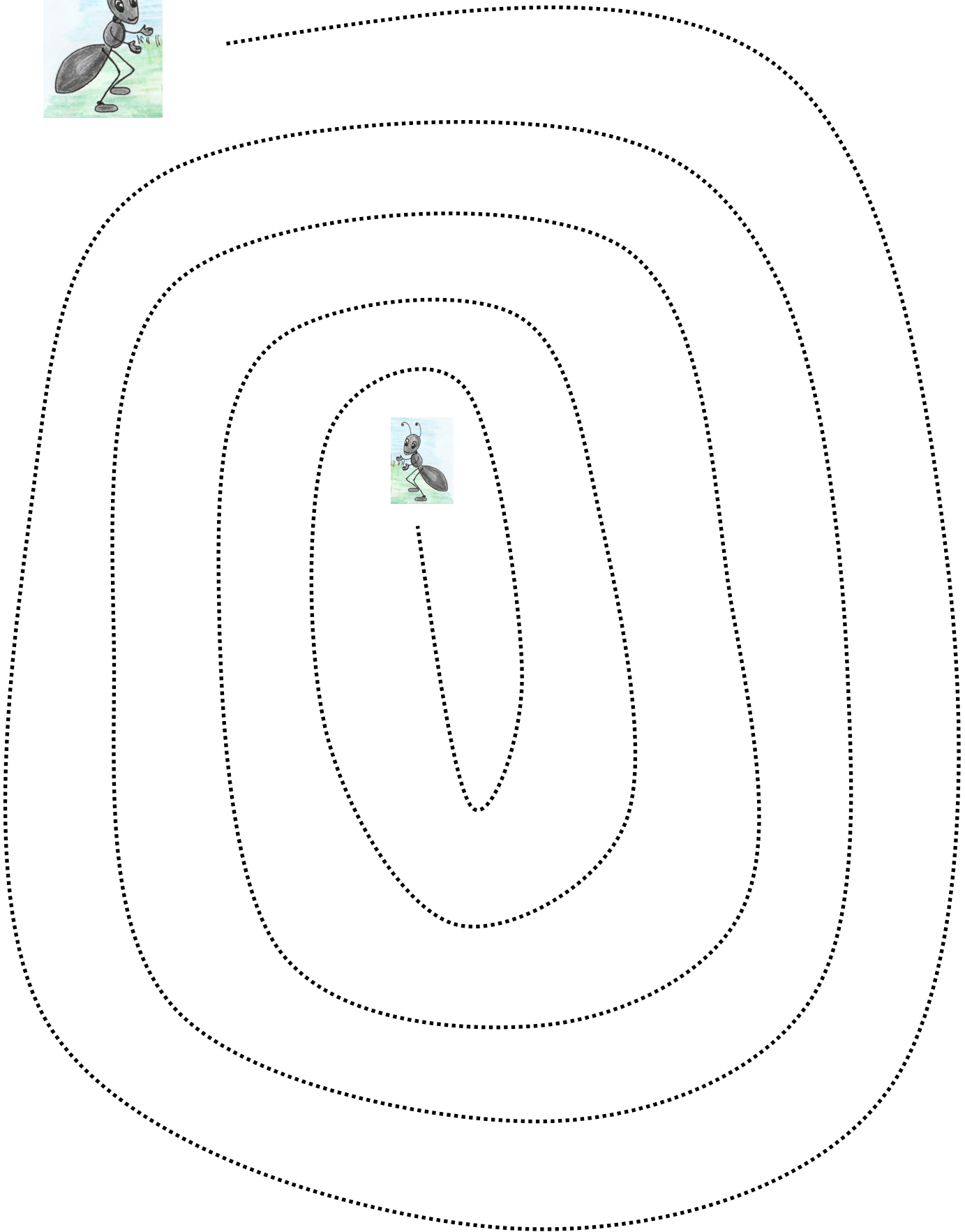
Tegn efter prik vejen som myren går.









Tegn efter prik vejen som myren går.




Tegn efter prik vejen som myren går.













Hvor mange af hver? Skriv tallet.

	<input type="text"/>		<input type="text"/>
	<input type="text"/>		<input type="text"/>
	<input type="text"/>		<input type="text"/>

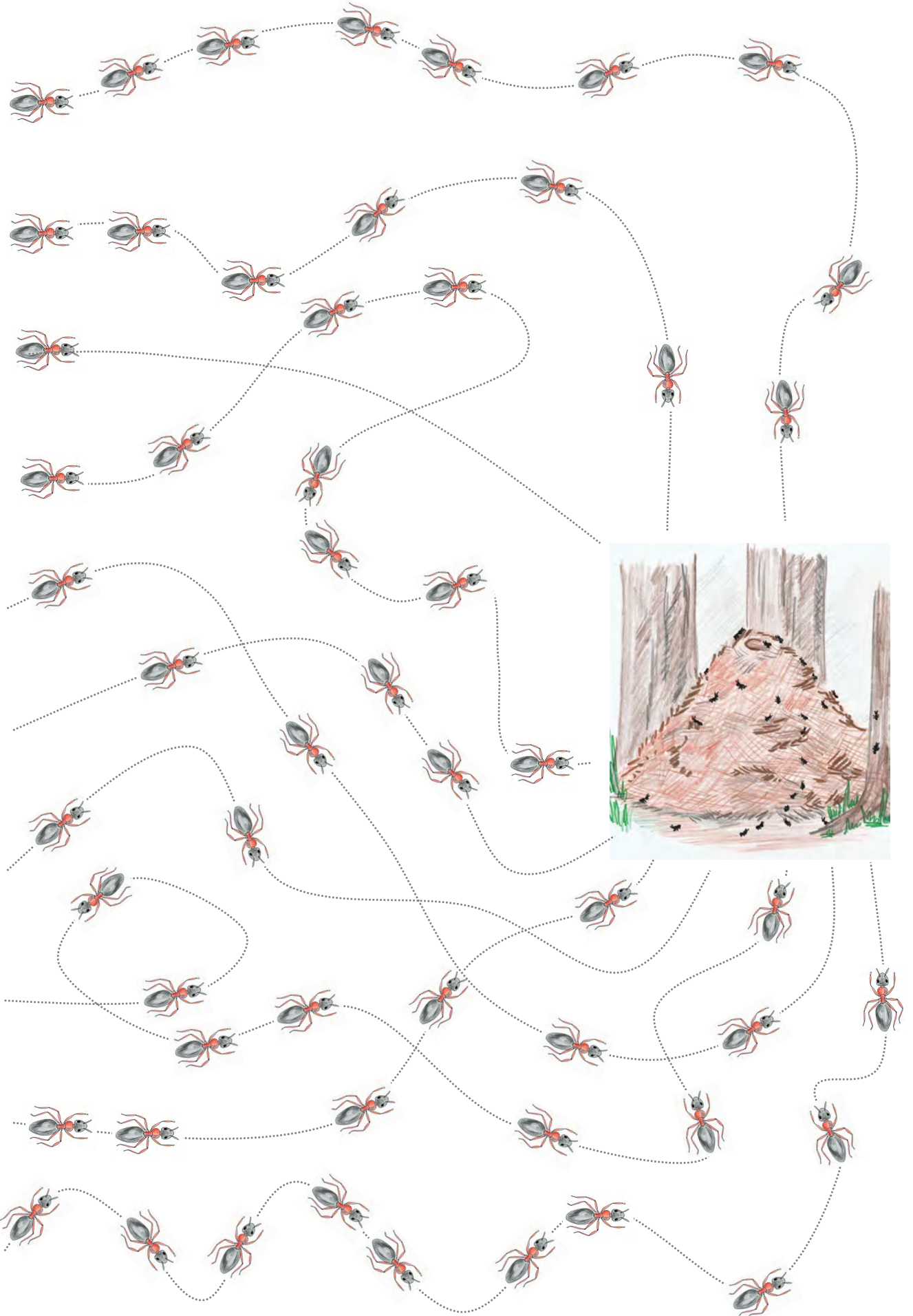


Hvor mange æg har myre dronningen lagt? Skriv tallet.

 A queen ant is shown next to a cluster of 10 light blue eggs. To the right of the eggs is a small empty square box for the answer.	 A queen ant is shown next to a cluster of 15 light blue eggs. To the right of the eggs is a small empty square box for the answer.
 A queen ant is shown next to a cluster of 12 light blue eggs. To the right of the eggs is a small empty square box for the answer.	 A queen ant is shown next to a cluster of 5 light blue eggs. To the right of the eggs is a small empty square box for the answer.
 A queen ant is shown next to a cluster of 8 light blue eggs. To the right of the eggs is a small empty square box for the answer.	 A queen ant is shown next to a cluster of 11 light blue eggs. To the right of the eggs is a small empty square box for the answer.
 A queen ant is shown next to a cluster of 14 light blue eggs. To the right of the eggs is a small empty square box for the answer.	 A queen ant is shown next to a cluster of 3 light blue eggs. To the right of the eggs is a small empty square box for the answer.
 A queen ant is shown next to a cluster of 9 light blue eggs. To the right of the eggs is a small empty square box for the answer.	 A queen ant is shown next to a cluster of 6 light blue eggs. To the right of the eggs is a small empty square box for the answer.



Hvor mange myrer er på vej til myretuen? Skriv tallet.



SKRIV ORD FRA HISTORIEN



BLOMSTER-

\_\_\_\_\_



MYRE-

\_\_\_\_\_



TUDSE-

\_\_\_\_\_



ROTTE-

\_\_\_\_\_



MEJER-

\_\_\_\_\_



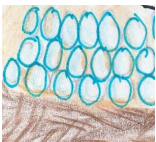
MYRETUE-

\_\_\_\_\_



FORRÅD-

\_\_\_\_\_



ÆG-

\_\_\_\_\_



LARVER-

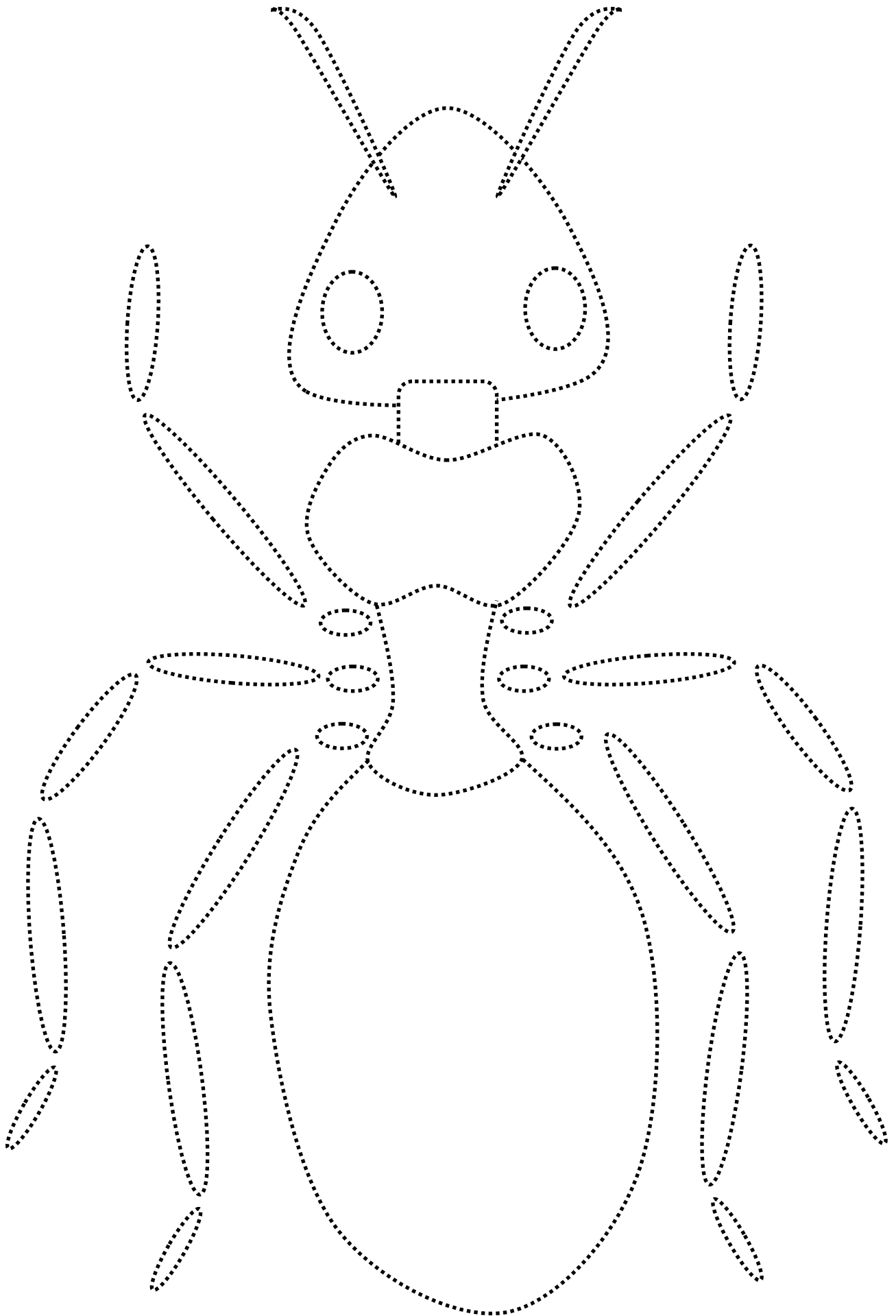
\_\_\_\_\_



DRONNING-

\_\_\_\_\_

Myren - Tegn efter prik



Myren - Tegn den anden halvdel

