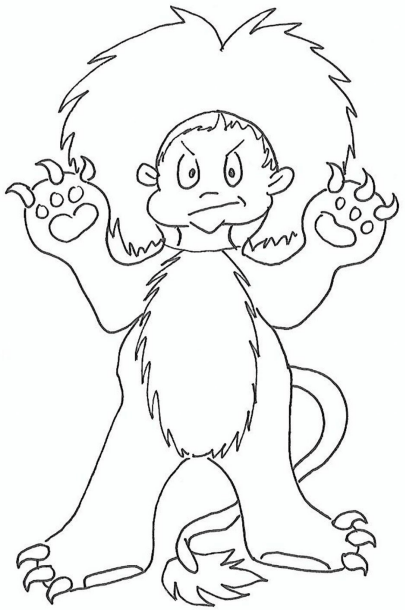

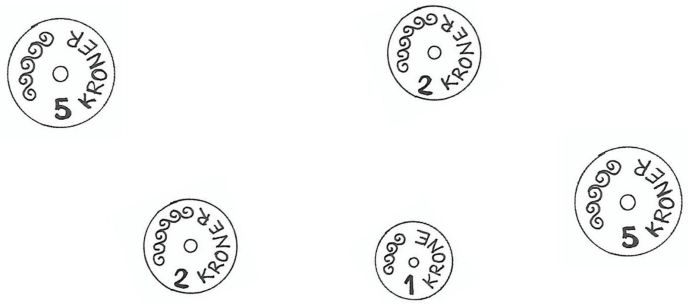

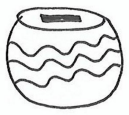

Hvor mange penge har LØVEN raslet ind?

= _____ KR

©www.printland.dk

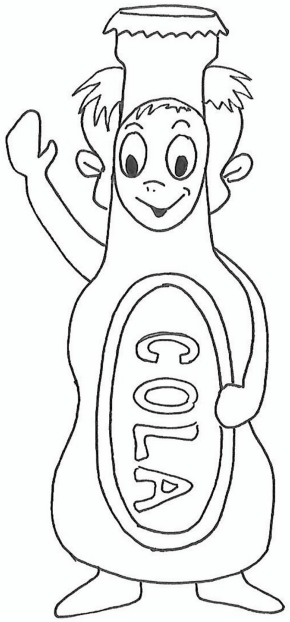

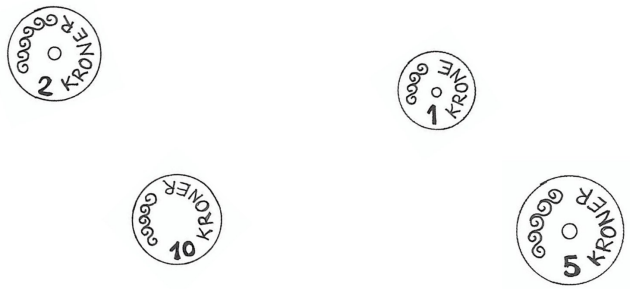

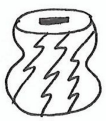

Hvor mange penge har SODAVANDEN raslet ind?

= _____ KR

©www.printland.dk