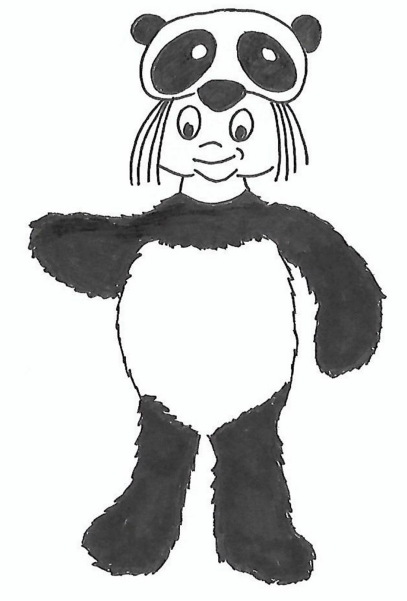

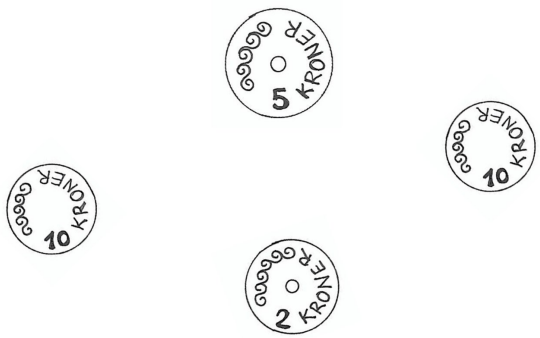

Hvor mange penge har PANDAEN raslet ind?

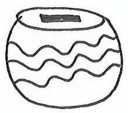 =	_____ KR

©www.printland.dk

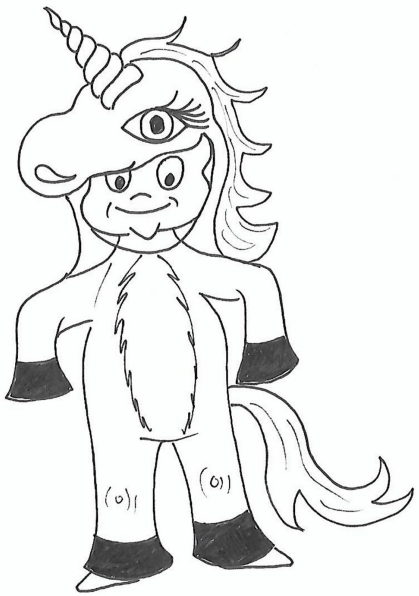

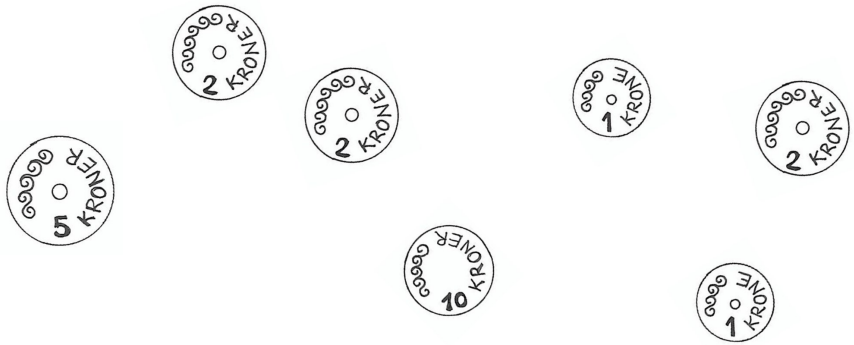

Hvor mange penge har ENHJØRNINGEN raslet ind?

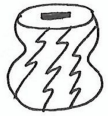 =	_____ KR

©www.printland.dk