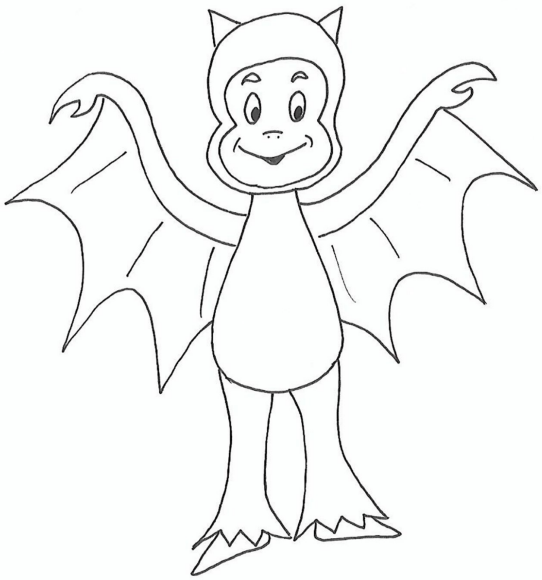

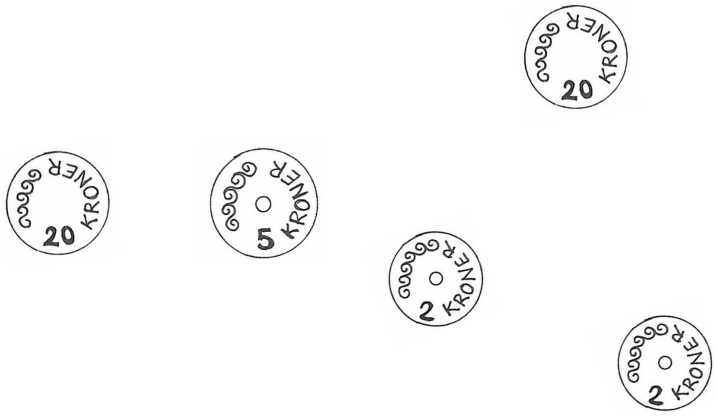

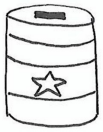

Hvor mange penge har FLAGERMUSEN raslet ind?

= _____ KR

©www.printland.dk

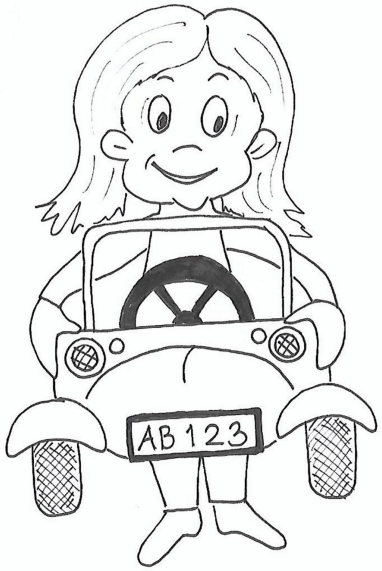

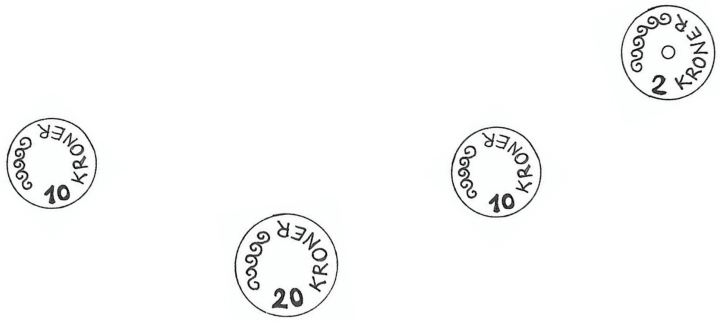

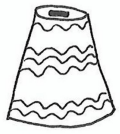

Hvor mange penge har BILEN raslet ind?

= _____ KR

©www.printland.dk