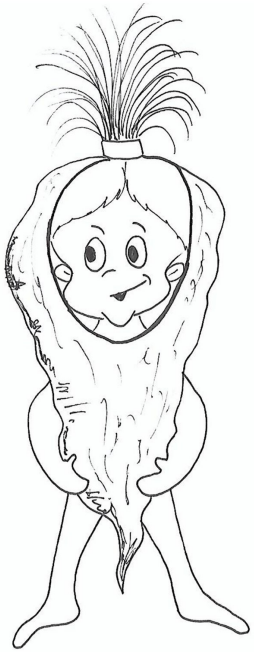

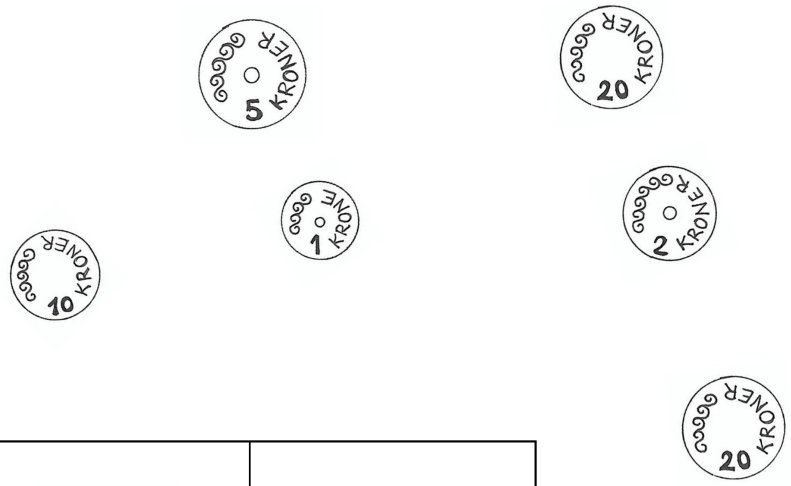

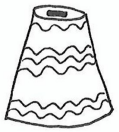

Hvor mange penge har GULERODEN raslet ind?

= _____ KR

©www.printland.dk

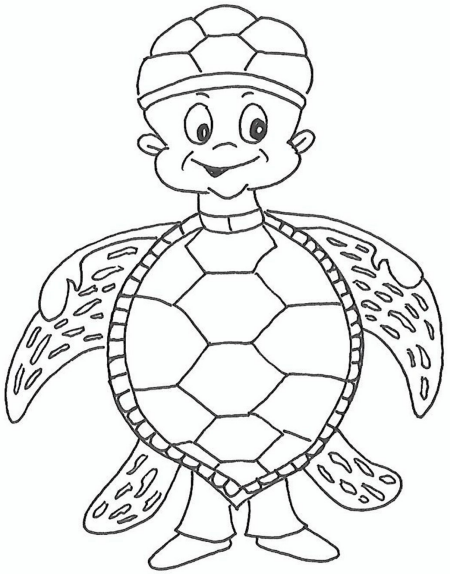

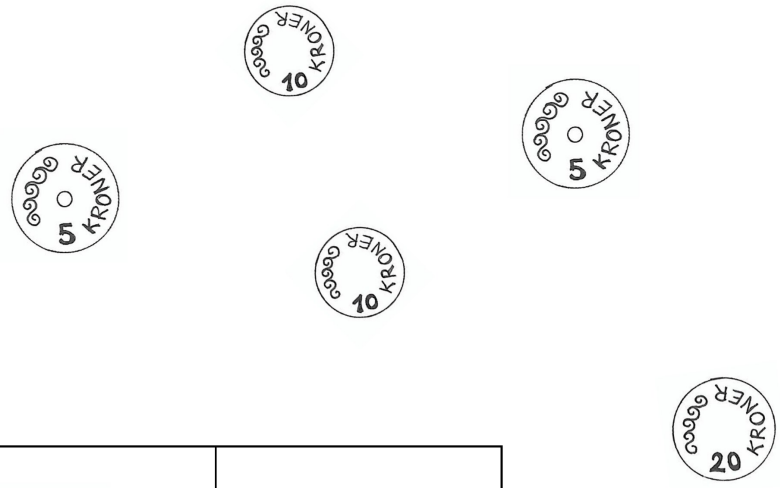

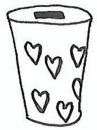

Hvor mange penge har SKILDPADDEN raslet ind?

= _____ KR

©www.printland.dk