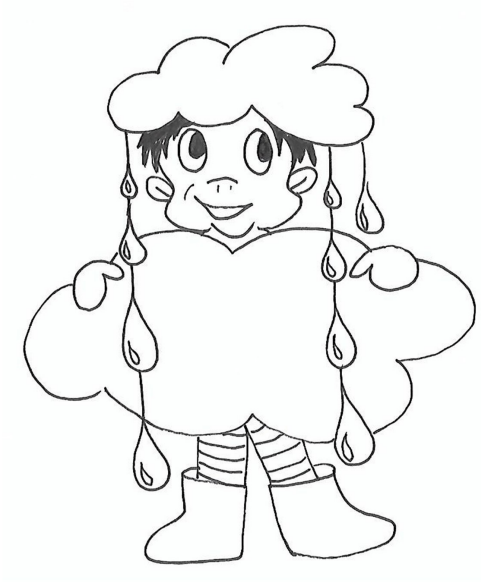

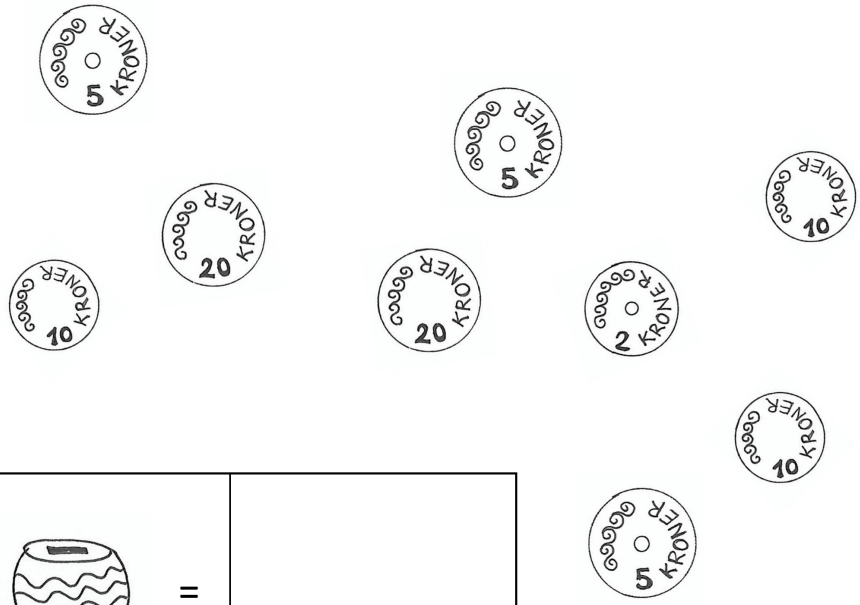

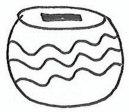

Hvor mange penge har SKYEN raslet ind?

= _____ KR

©www.printland.dk

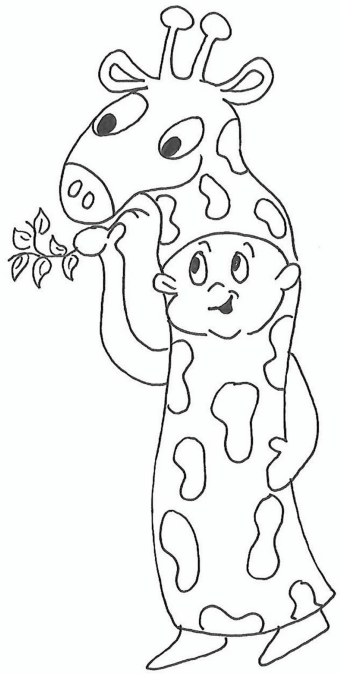

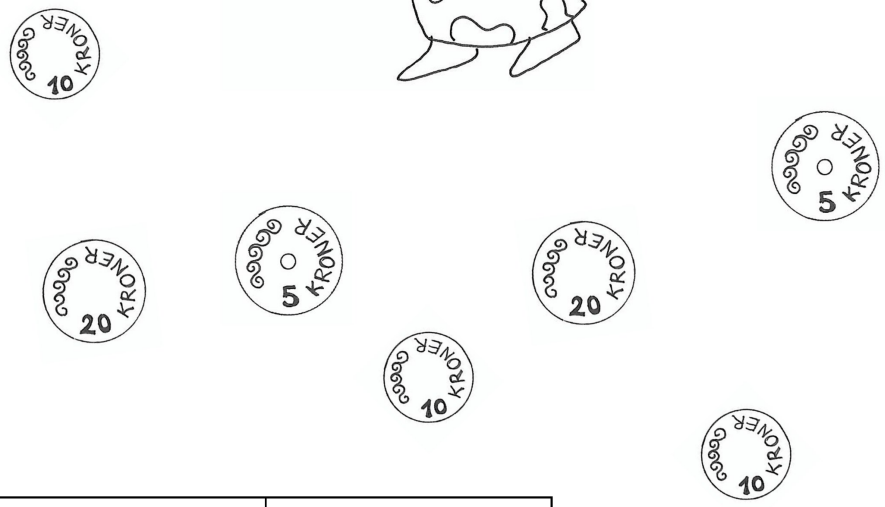

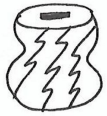

Hvor mange penge har GIRAFFEN raslet ind?

= _____ KR

©www.printland.dk