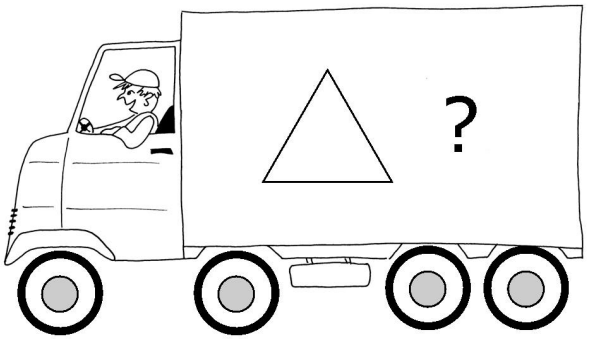

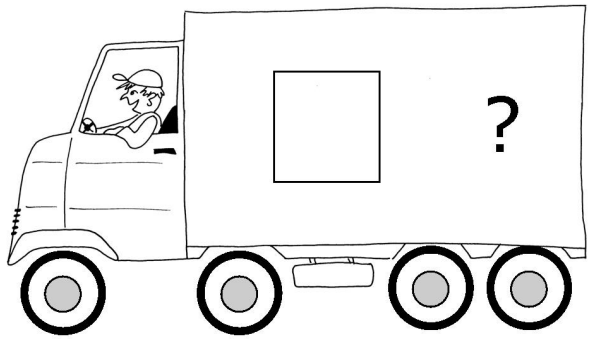

Hvor mange store trekanter kan der være i lastbilen?

Skriv tallet

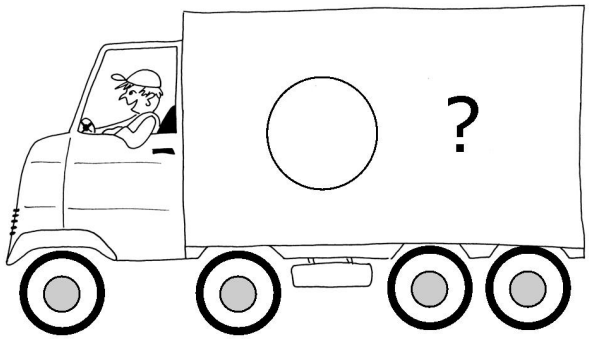

Hvor mange store firkanter kan der være i lastbilen?

Skriv tallet

© www.printland.dk

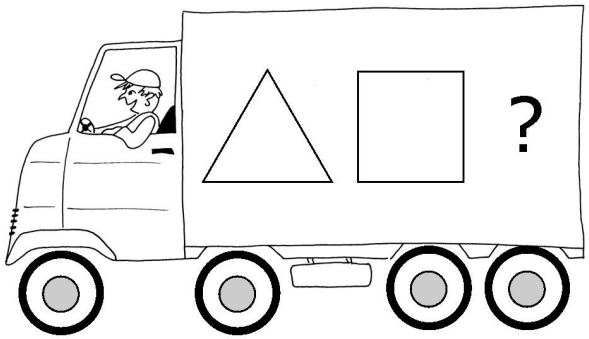

Hvor mange store cirkler kan der være i lastbilen?

Skriv tallet

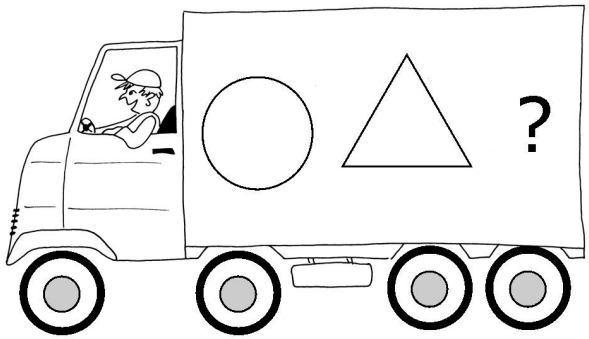

Hvor mange store trekanter & firkanter kan der være i lastbilen?

Skriv tallet

© www.printland.dk

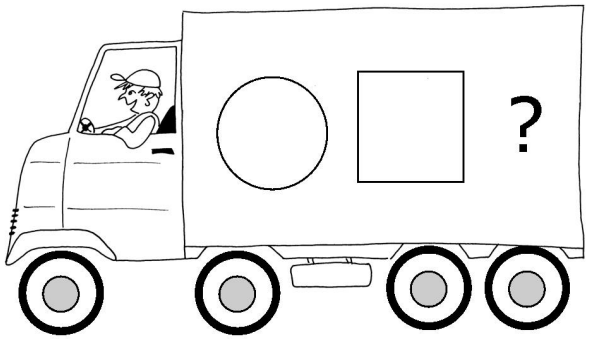

Hvor mange store cirkler
& trekanter kan der
være i lastbilen?

Skriv tallet

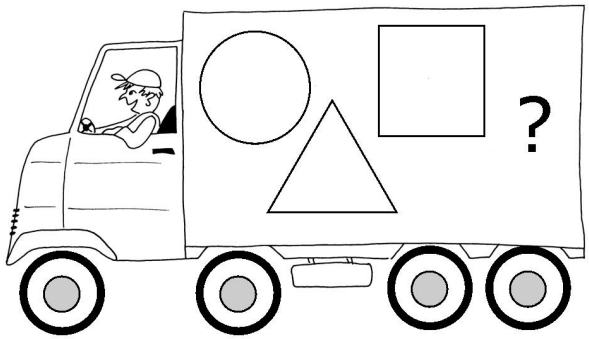

Hvor mange store cirkler
& firkanter kan der
være i lastbilen?

Skriv tallet

© www.printland.dk

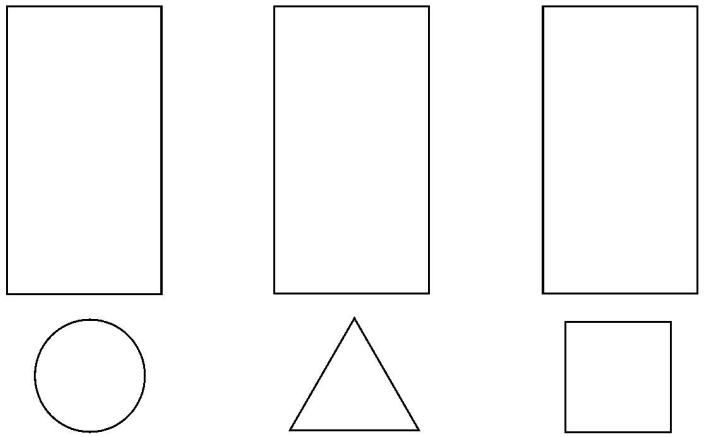

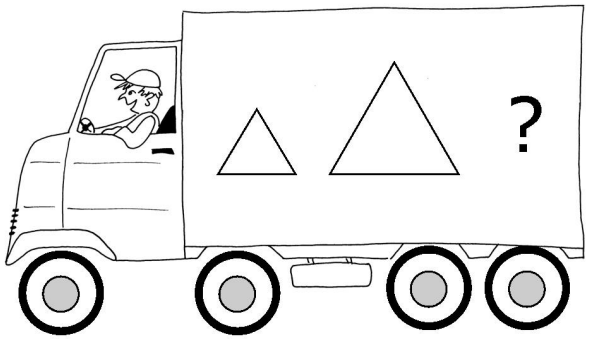

Hvor mange store cirkler trekanter & firkanter kan der være i lastbilen?

Skriv tallet

Hvor mange små & store trekanter kan der være i lastbilen?

Skriv tallet

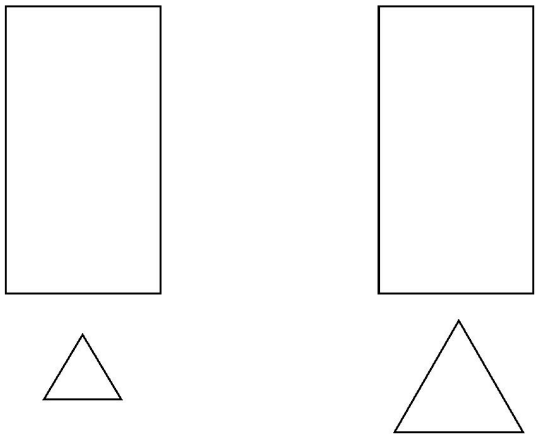

© www.printland.dk

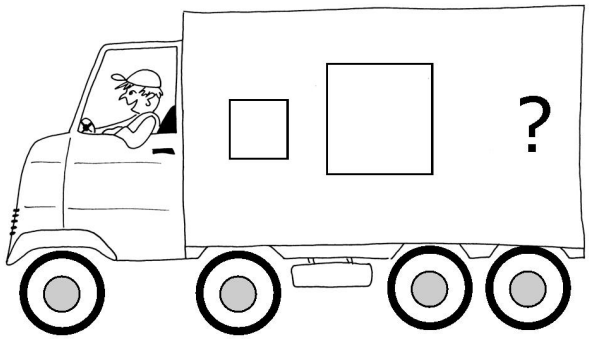

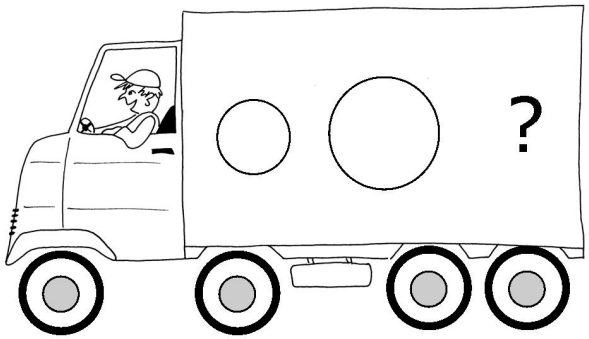

Hvor mange små & store firkanter kan der være i lastbilen?

Skriv tallet

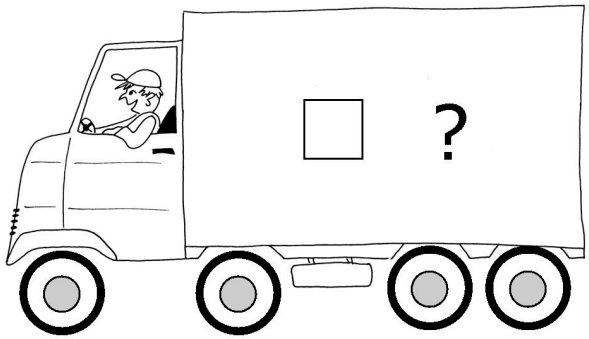

Hvor mange små & store cirkler kan der være i lastbilen?

Skriv tallet

© www.printland.dk

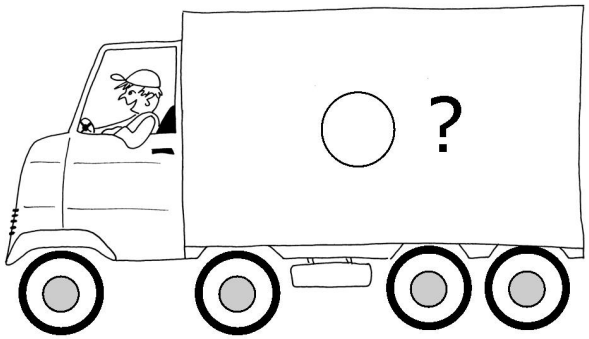

Hvor mange små firkanter kan der være i lastbilen?

Skriv tallet

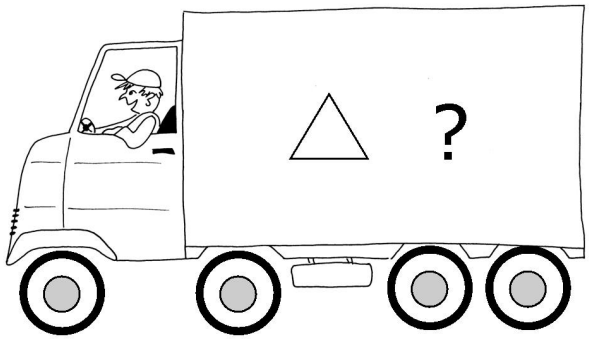

Hvor mange små cirkler kan der være i lastbilen?

Skriv tallet

© www.printland.dk

Hvor mange små trekanter kan der være i lastbilen?

Skriv tallet

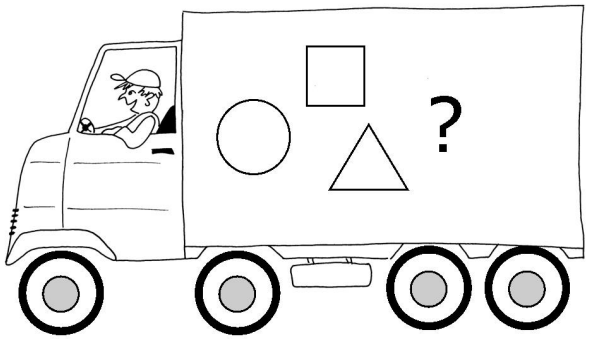

Hvor mange små cirkler, trekanter & firkanter kan der være i lastbilen?

Skriv tallet

© www.printland.dk