Hvad koster sættet?

1

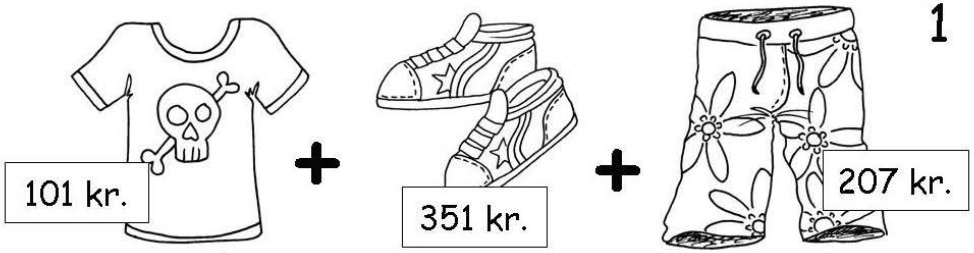

= _____ kr.

2

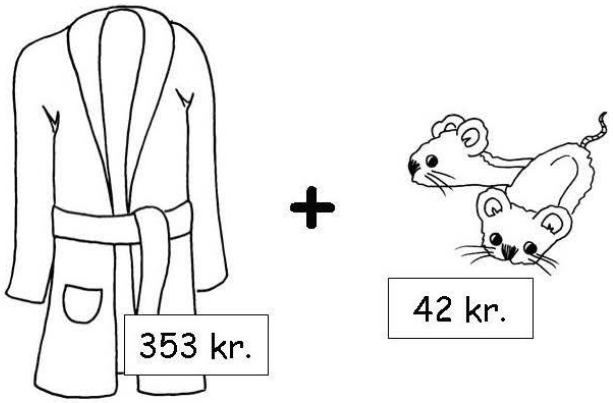

= _____ kr.

Hvad koster sættet?

3

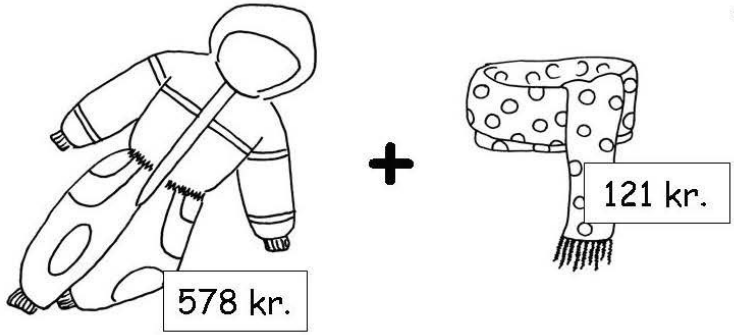

= _____ kr.

4

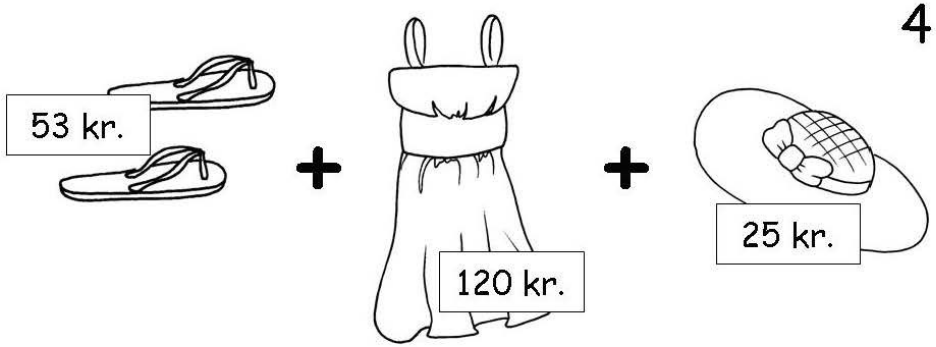

= _____ kr.

©www.printland.dk

Hvad koster sættet?

5

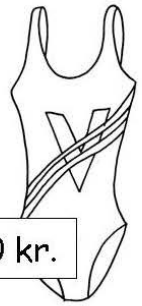

+

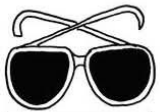

+

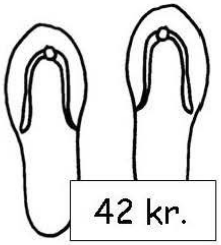

= _____ kr.

6

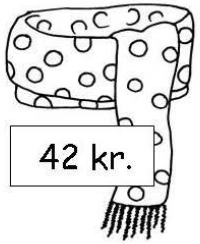

+

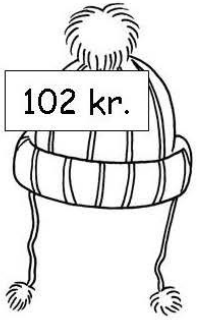

+

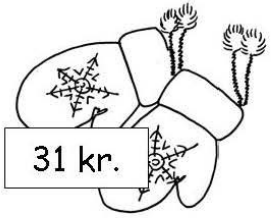

= _____ kr.

Hvad koster sættet?

7

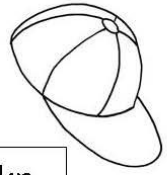

+

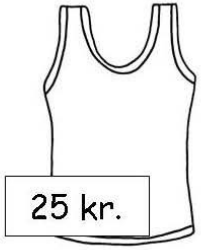

+

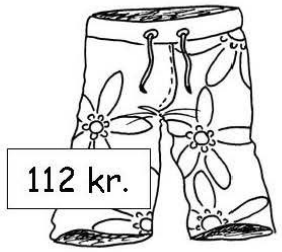

= _____ kr.

8

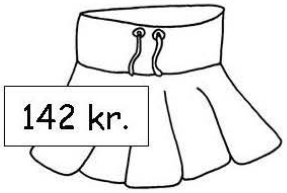

+

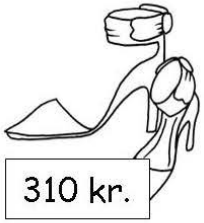

+

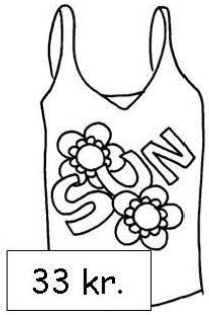

= _____ kr.

©www.printland.dk

Hvad koster sættet?

9

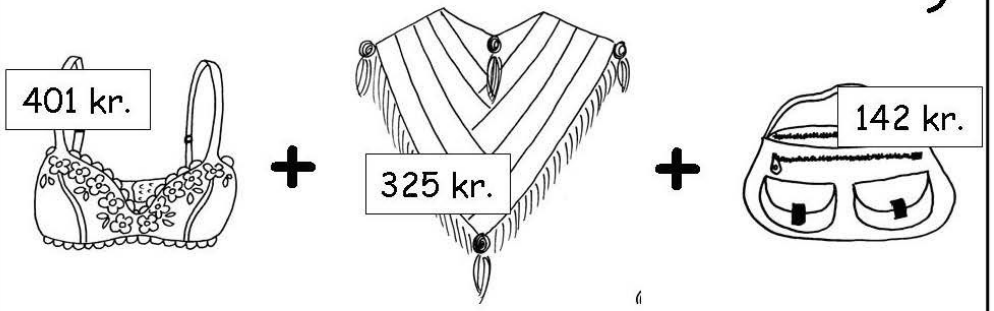

= _____ kr.

10

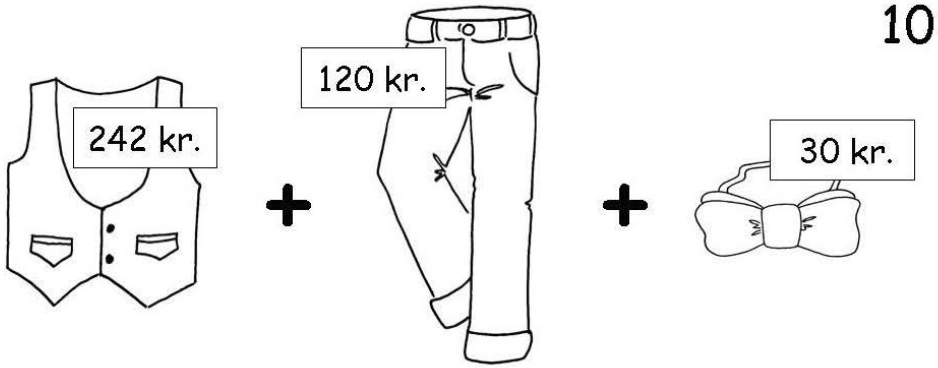

= _____ kr.

Hvad koster sættet?

11

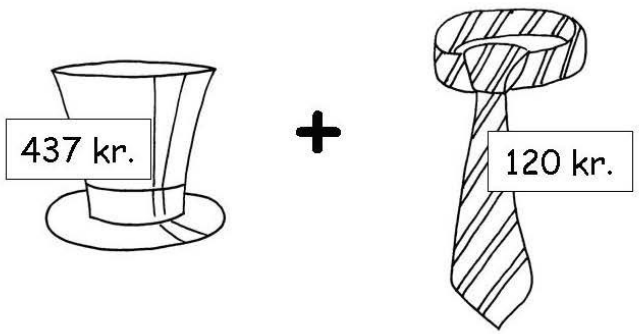

= _____ kr.

12

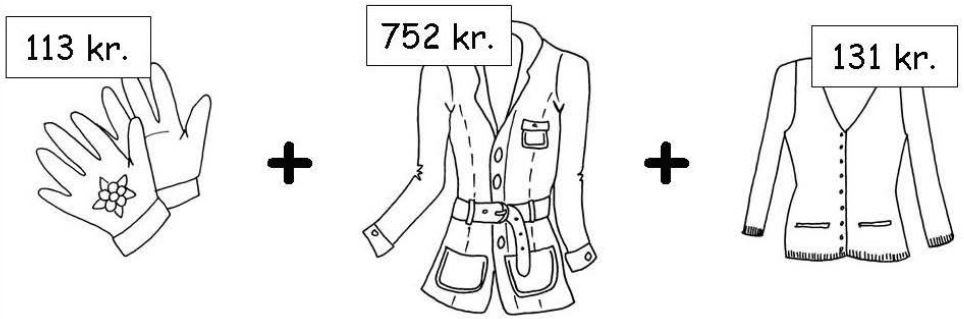

= _____ kr.

©www.printland.dk

Hvad koster sættet?

13

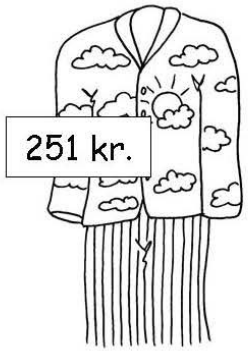

+

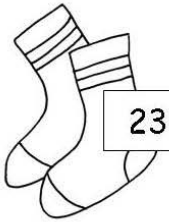

= _____ kr.

14

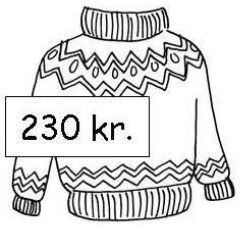

+

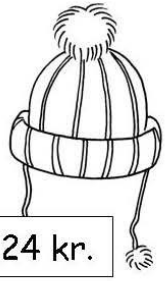

+

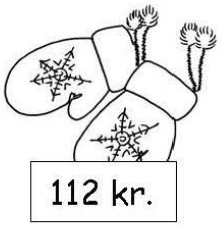

= _____ kr.

Hvad koster sættet?

15

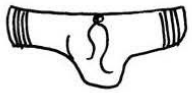

+

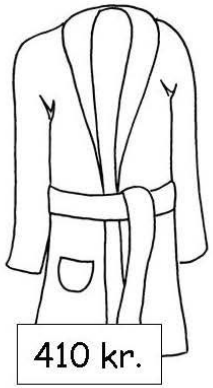

+

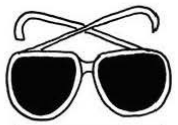

= _____ kr.

16

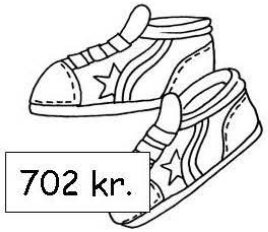

+

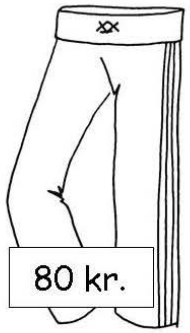

+

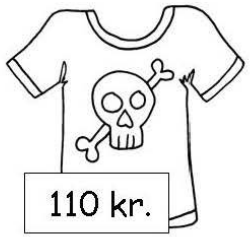

= _____ kr.

©www.printland.dk

Hvad koster sættet?

17

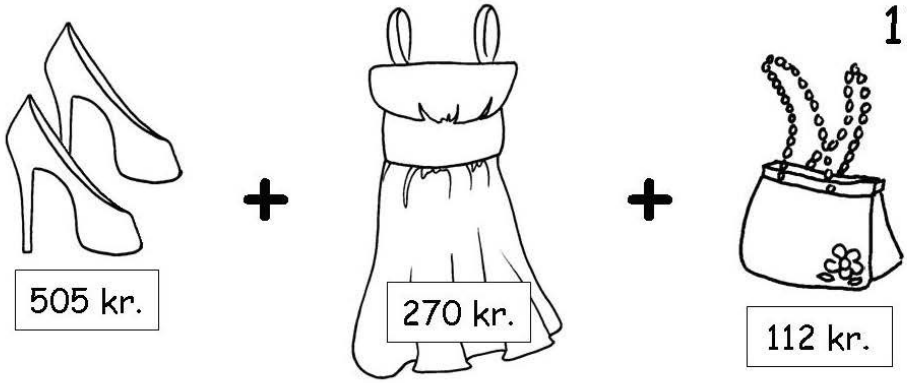

= _____ kr.

18

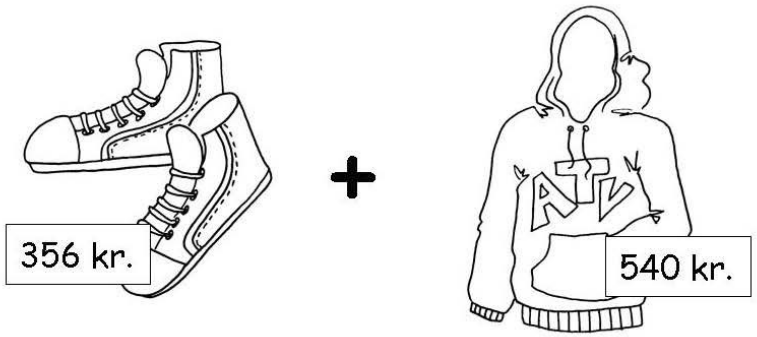

= _____ kr.

Hvad koster sættet?

19

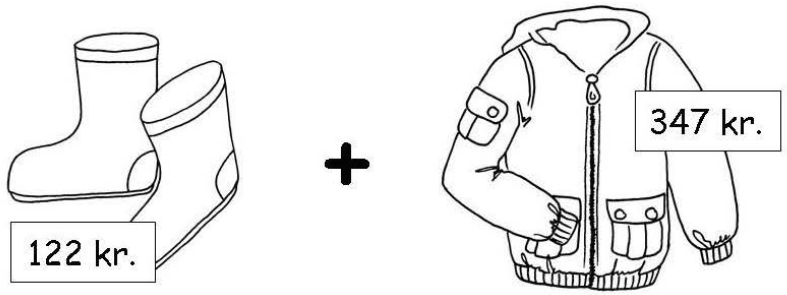

= _____ kr.

20

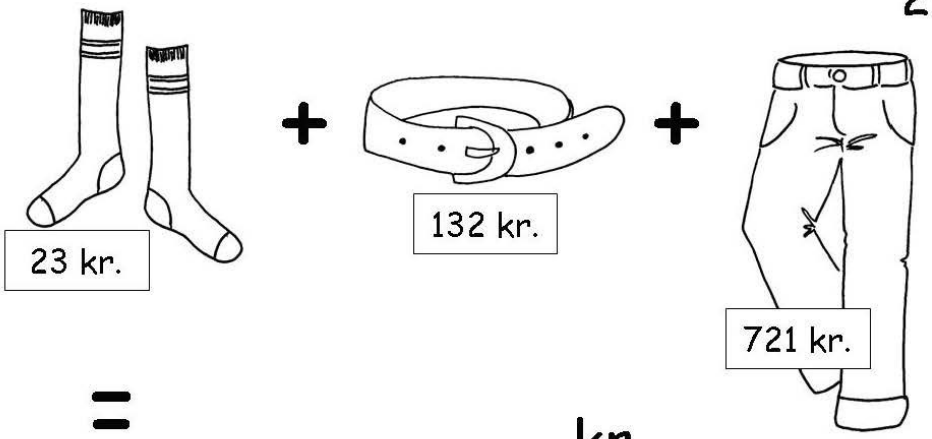

= _____ kr.

©www.printland.dk

Hvad koster sættet?

21

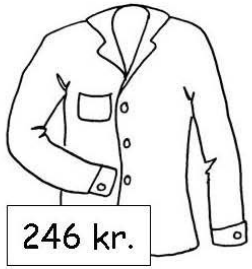

+

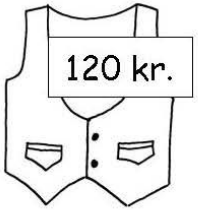

+

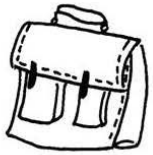

= _____ kr.

22

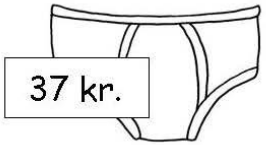

+

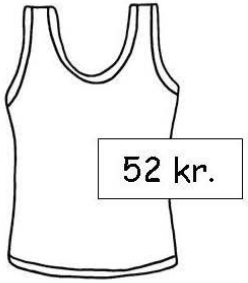

= _____ kr.

Hvad koster sættet?

23

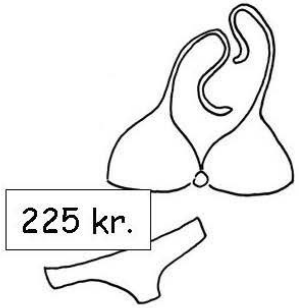

+

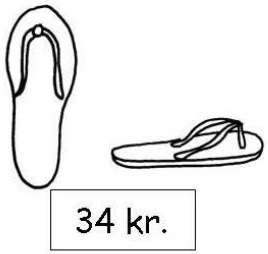

= _____ kr.

24

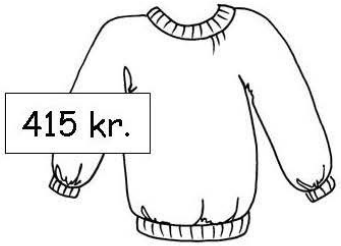

+

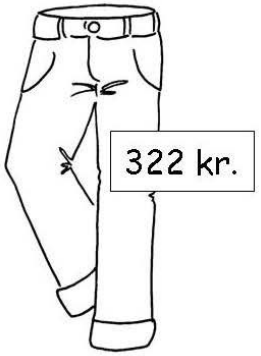

= _____ kr.

©www.printland.dk

Hvad koster sættet?

25

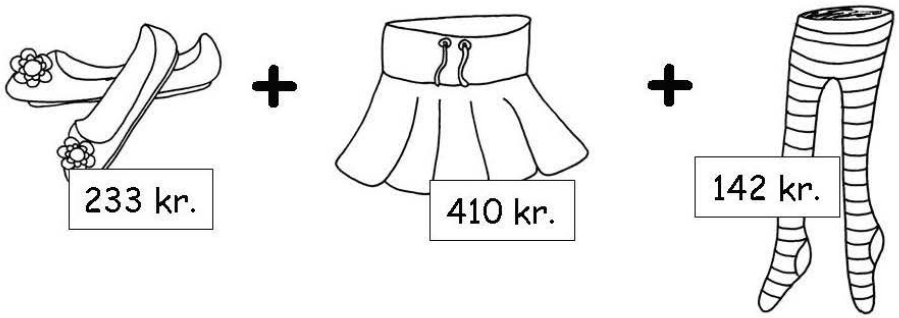

= _____ kr.

26

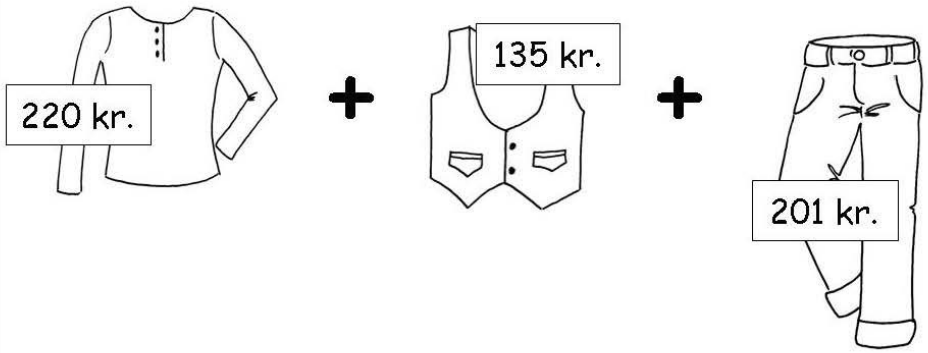

= _____ kr.

Hvad koster sættet?

27

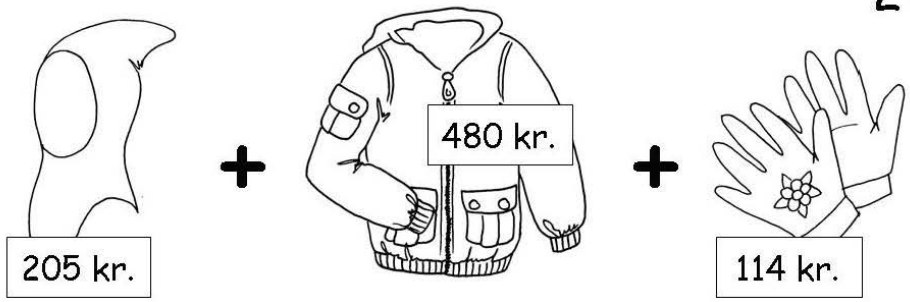

= _____ kr.

28

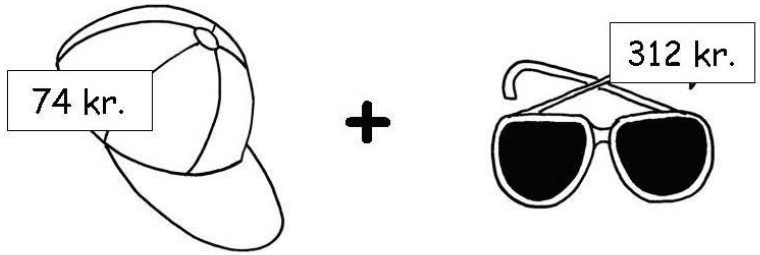

= _____ kr.

©www.printland.dk

Hvad koster sættet?

29

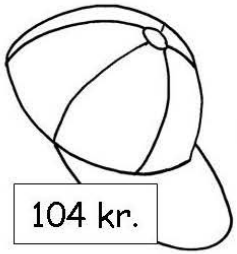

+

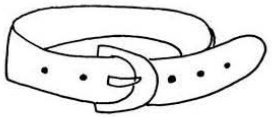

+

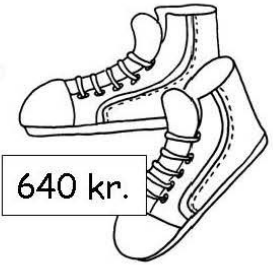

= _____ kr.

30

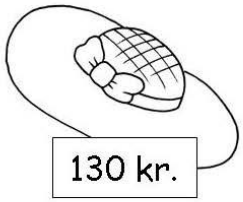

+

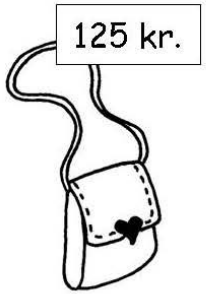

+

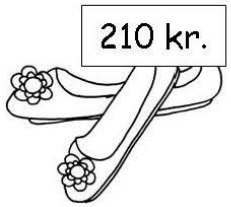

= _____ kr.

©www.printland.dk