Hvad koster sættet?

5

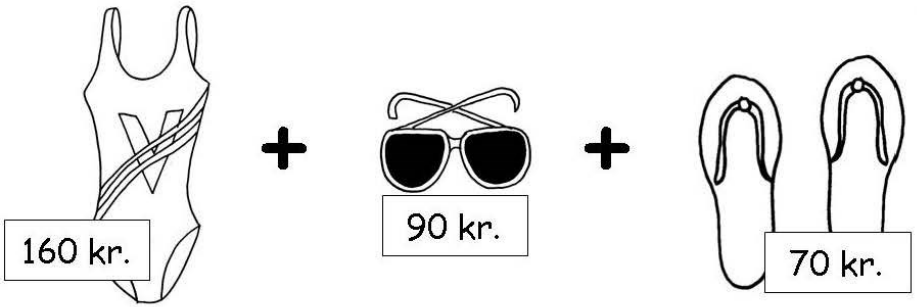

= _____ kr.

6

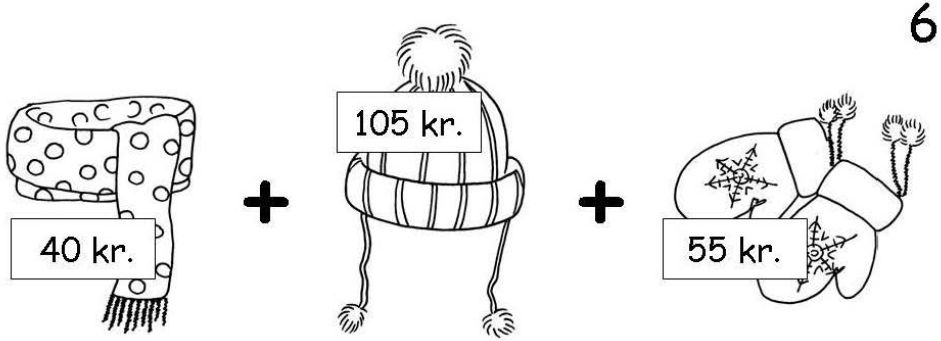

= _____ kr.

Hvad koster sættet?

7

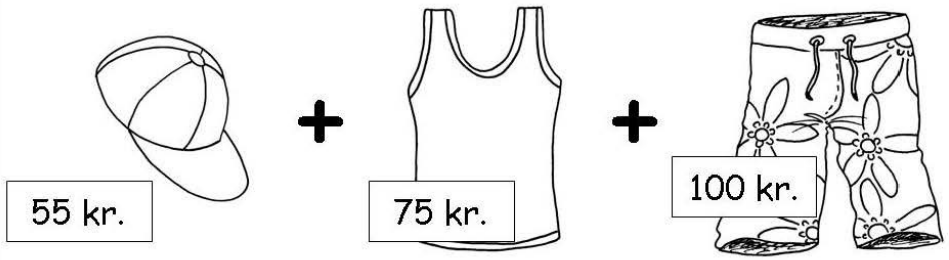

= _____ kr.

8

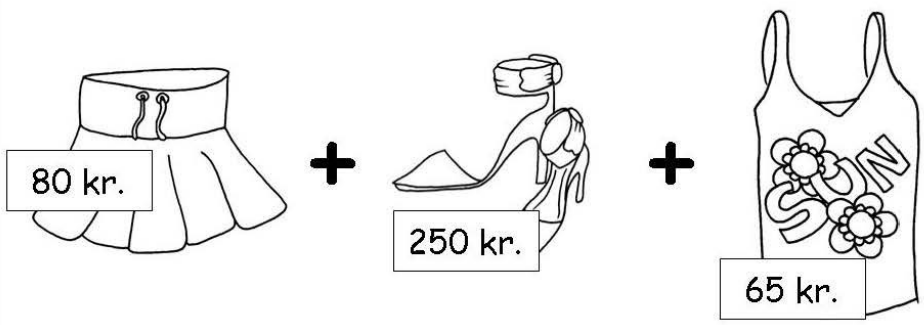

= _____ kr.

©www.printland.dk