Sjov med dino 9

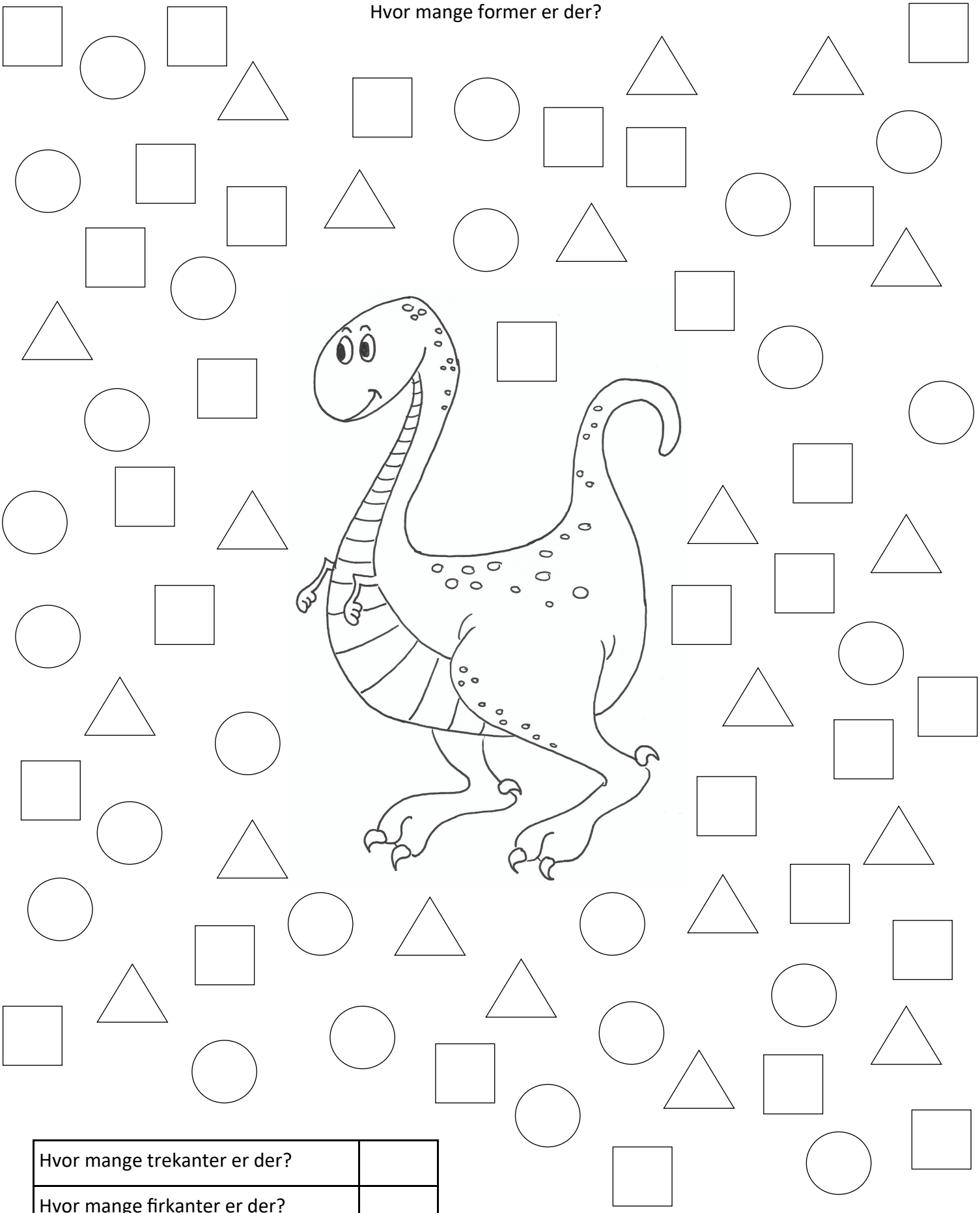

Hvor mange former er der?

Hvor mange trekanter er der?	
Hvor mange firkanter er der?	
Hvor mange cirkler er der?	

©www.printland.dk

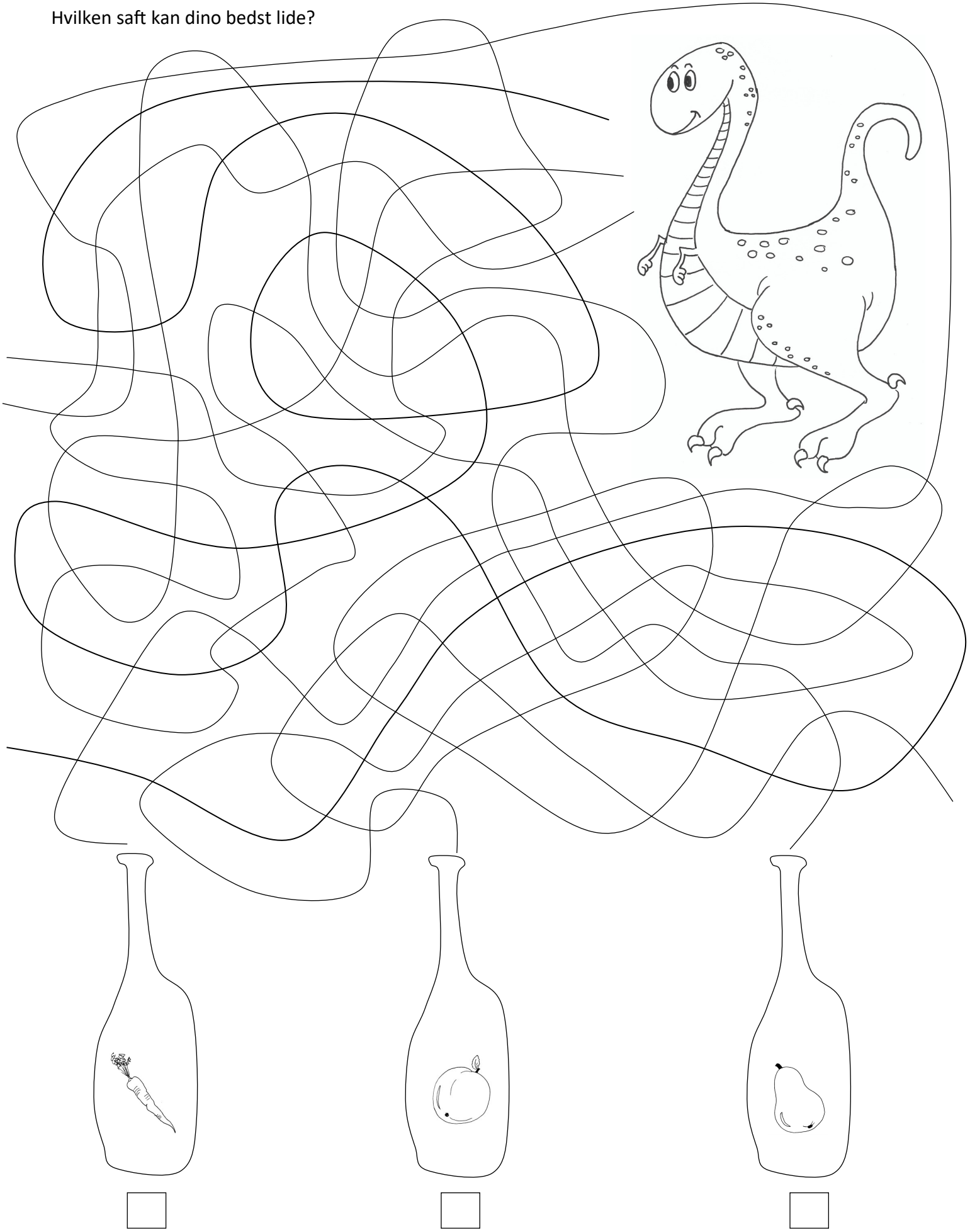

Hvilken saft kan dino bedst lide?

©www.printland.dk

Hvor meget har dino købt for?

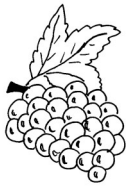

15 kr

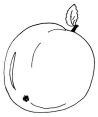

3 kr

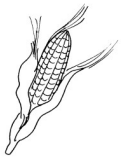

5 kr

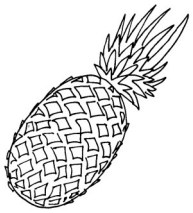

10 kr

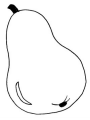

2 kr

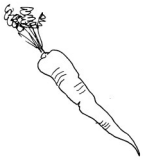

1 kr

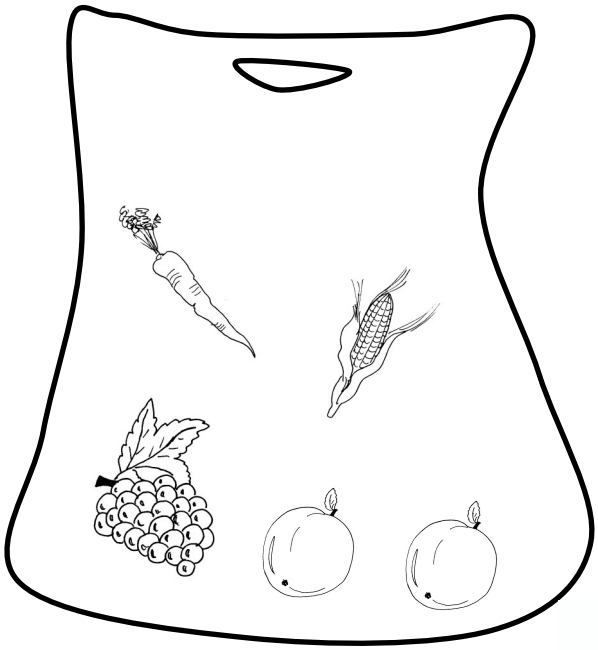

_____ Kr

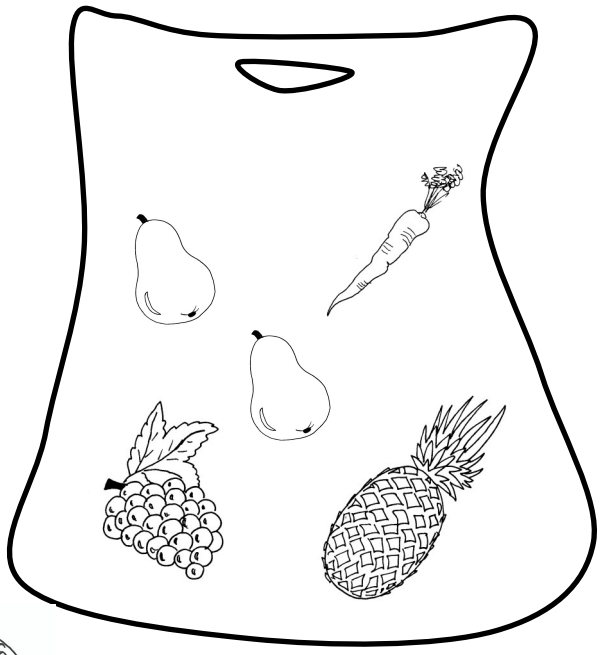

_____ Kr

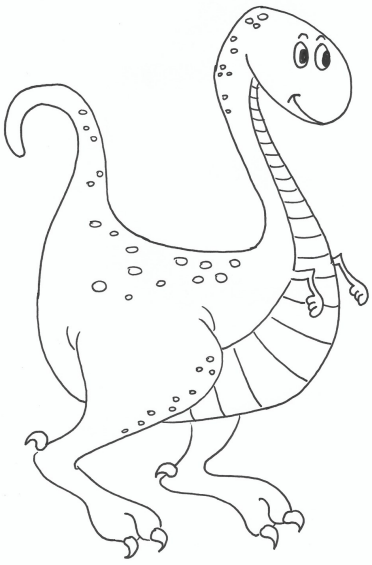

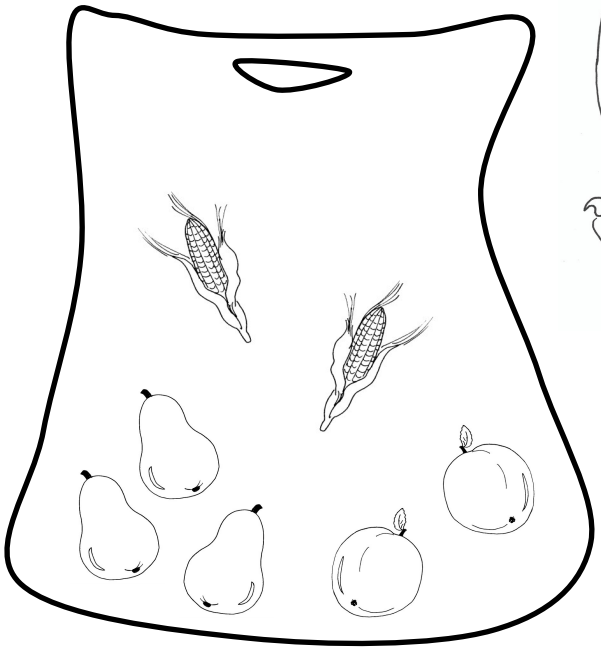

_____ Kr

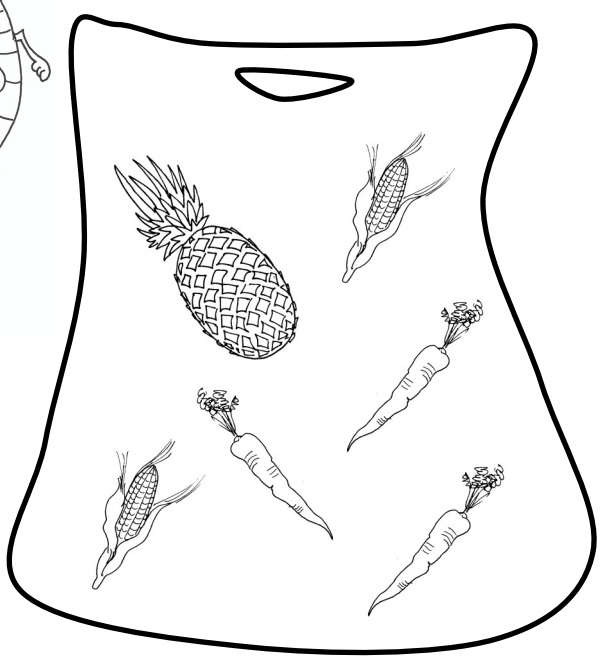

_____ Kr

©www.printland.dk

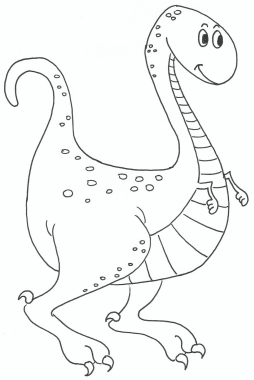

Læg sammen

13 + 13 =		13 + 16 =	
18 + 10 =		14 + 16 =	
17 + 13 =		7 + 14 =	

Navn:

12 + 17 =		3 + 17 =	
10 + 9 =		6 + 16 =	
12 + 18 =		19 + 19 =	

©www.printland.dk

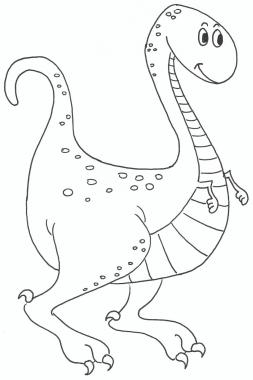

Træk fra

30 - 9 =		28 - 15 =	
26 - 18 =		27 - 19 =	
24 - 2 =		30 - 10 =	

Navn:

29 - 14 =		25 - 15 =	
30 - 26 =		23 - 17 =	
28 - 14 =		30 - 3 =	

©www.printland.dk